Name: ..... Date: .....

Instructions:

Fill in the gaps on this sheet to show how many sacks of coal are on each barge.

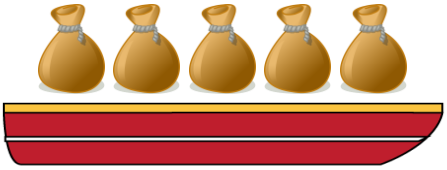	5	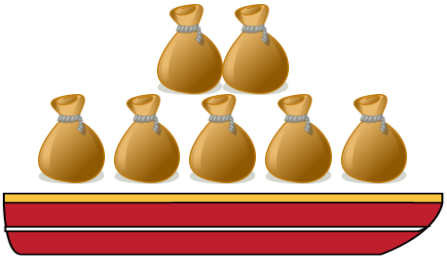	
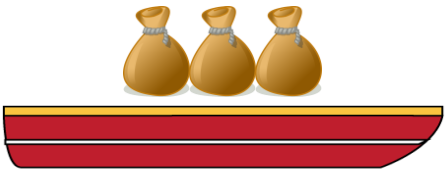			2
	4	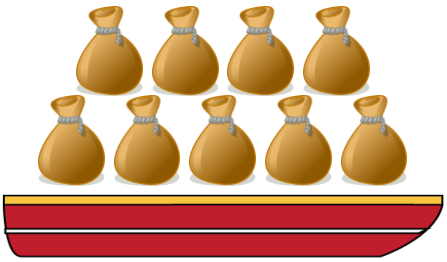	
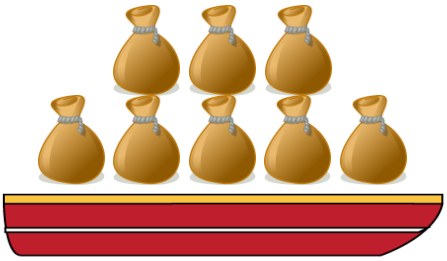		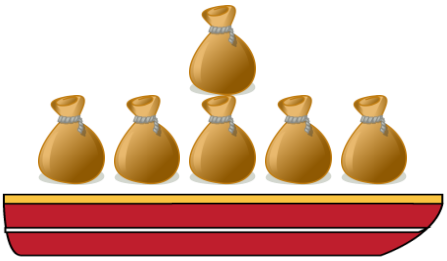	
	10	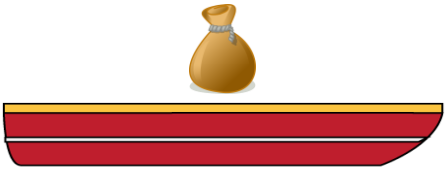	

This resource is one of a group of resources for KS1, 2 and 3 on the subject of the Somerset Coal Canal and coalfield.

More information from the Somersetshire Coal Canal Society.

heritage lottery fund
LOTTERY FUNDED